WALT: find number bonds to 20 21.1.20

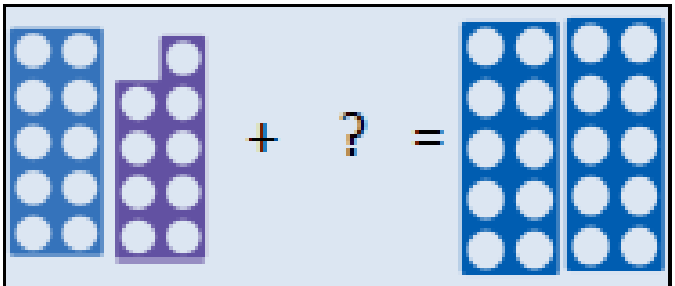

19 + ☐ = 20

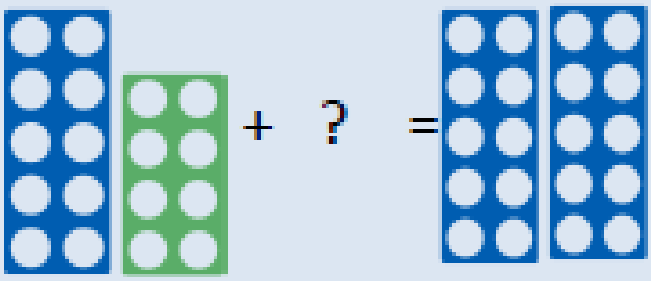

18 + ☐ = 20

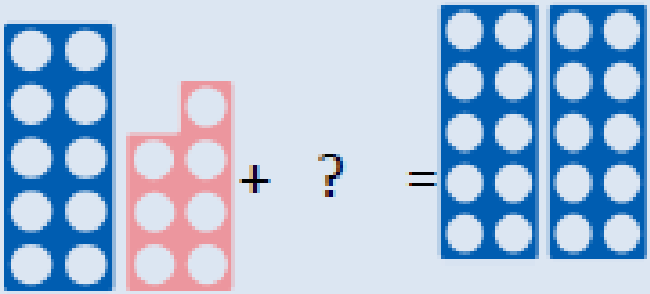

17 + ☐ = 20

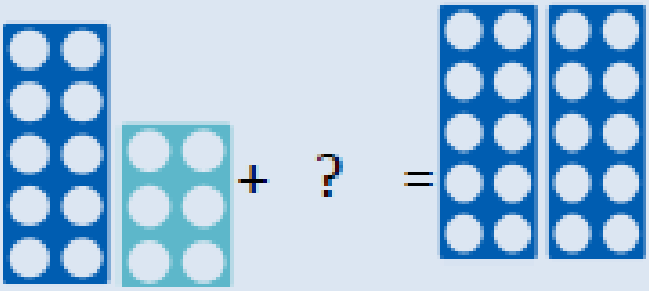

16 + ☐ = 20

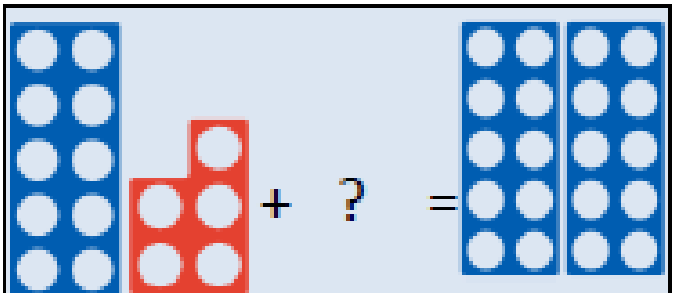

15 + ☐ = 20

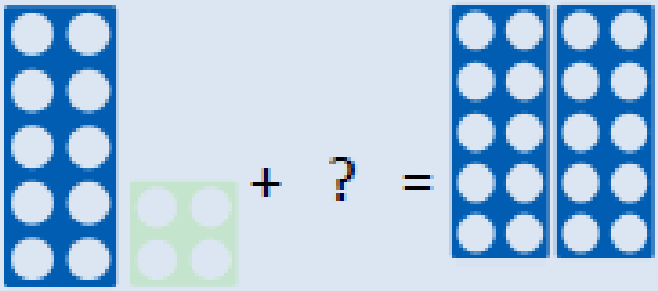

14 + ☐ = 20

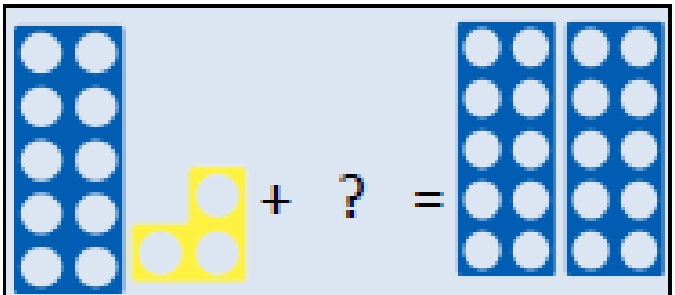

13 + ☐ = 20

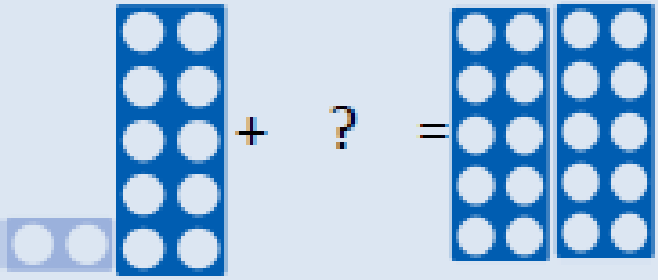

12 + ☐ = 20

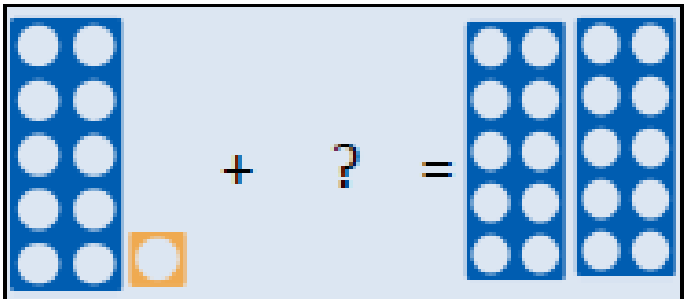

11 + ☐ = 20

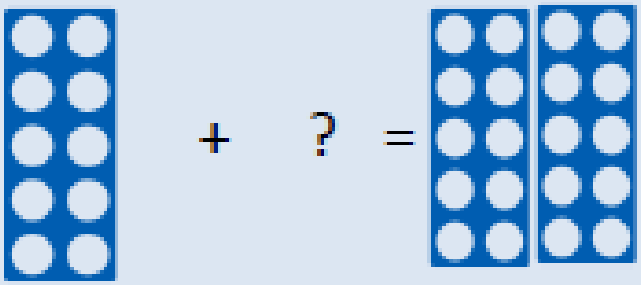

10 + ☐ = 20

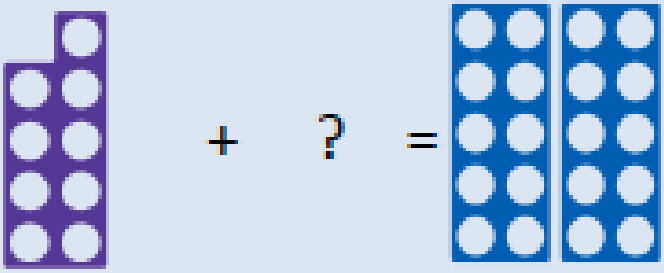

9 + ☐ = 20

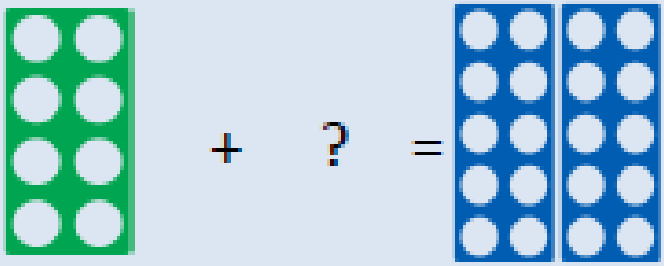

8 + ☐ = 20

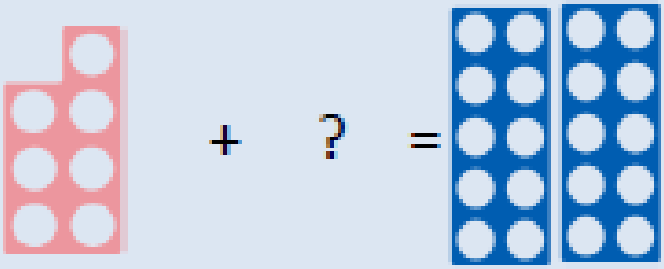

7 + ☐ = 20

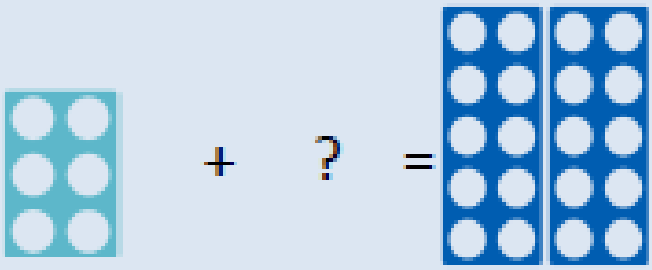

6 + ☐ = 20

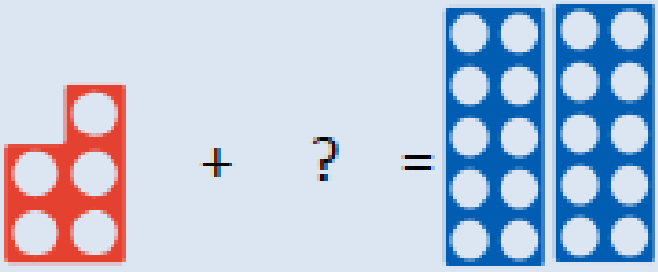

5 + ☐ = 20

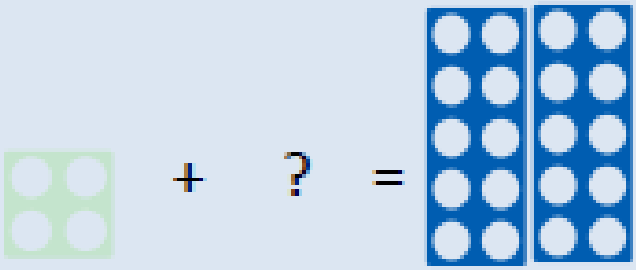

4 + ☐ = 20

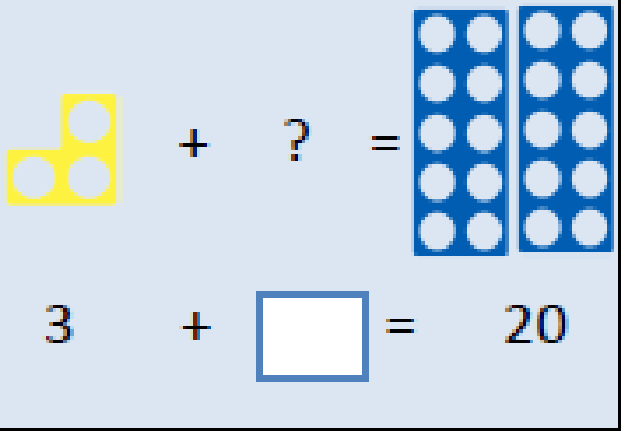

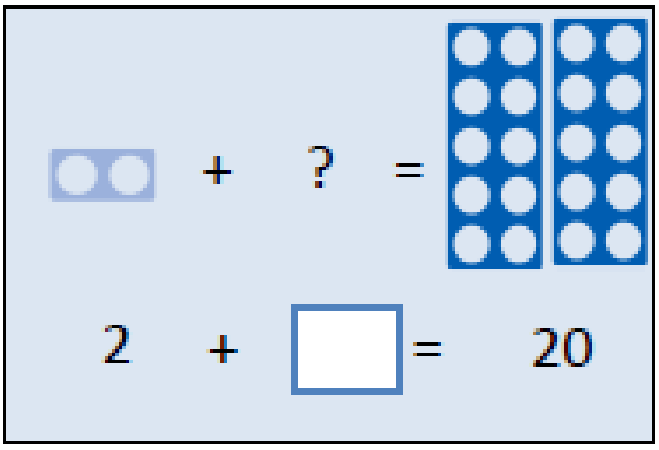

+ ? =
3 + = 20

+ ? =

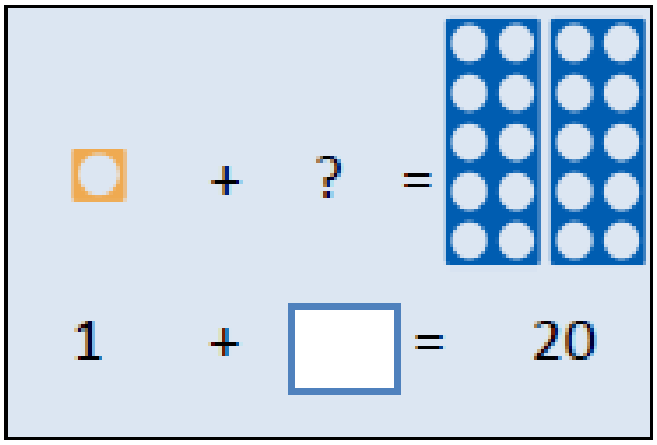

2 + = 20

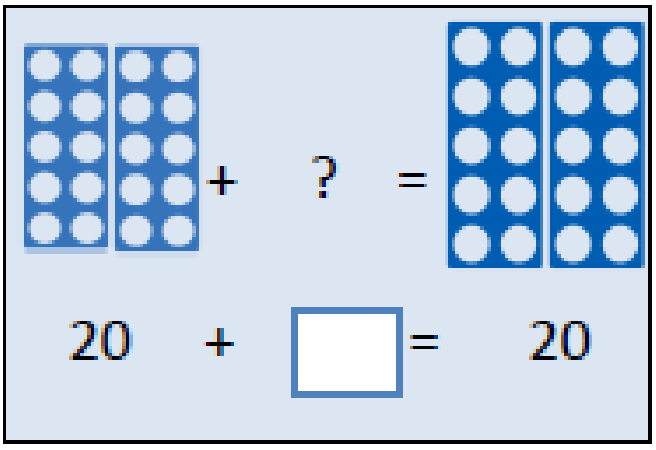

+ ? =
1 + = 20

+ ? =
20 + = 20