Place Value

Name: ..... Date: .....

Write how many groups of tens and ones there are.

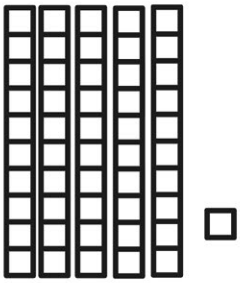	_____ tens _____ ones _____ + _____= _____
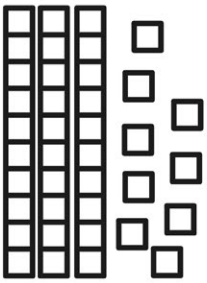	_____ tens _____ ones _____ + _____= _____
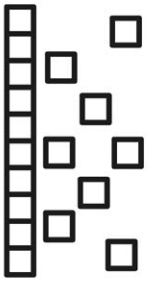	_____ tens _____ ones _____ + _____= _____
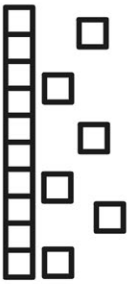	_____ tens _____ ones _____ + _____= _____
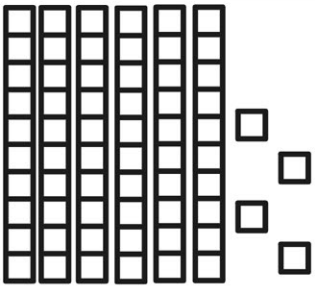	_____ tens _____ ones _____ + _____= _____

Copyright © Twinkl Ltd