Key Learning: to identify the number bonds to 10 7.10.2021

Success Criteria:

I can practically make number bonds to 10 using concrete resources
I know what commutative means
I can identify all 11 number bonds to 10
I can write the number bonds as addition equations
Deepening – application of number bonds

Practise and consider

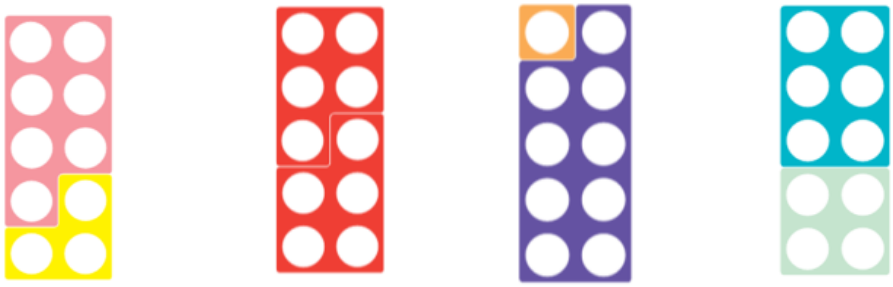

Match the Numicon number bond to 10 to the addition equation:

5 + 5 6 + 4 7 + 3 9 + 1

Independent task

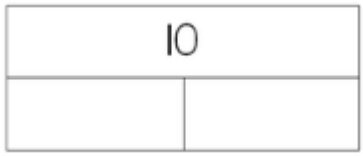

Fill in the blank bar models with number bonds to 10 and write the addition equations underneath them:

_____ + _____ = 10

_____ + _____ = 10

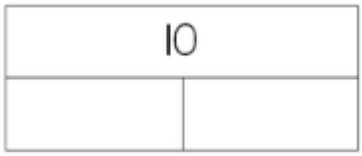

_____ + _____ = 10

_____ + _____ = 10

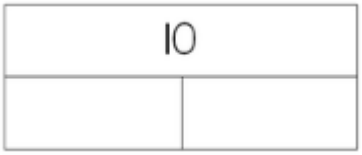

_____ + _____ = 10

_____ + _____ = 10

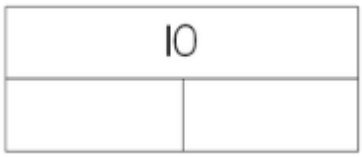

_____ + _____ = 10

_____ + _____ = 10

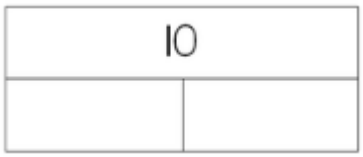

_____ + _____ = 10

_____ + _____ = 10

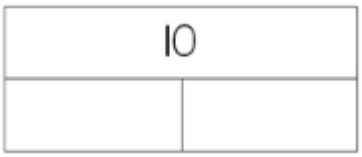

_____ + _____ = 10

_____ + _____ = 10