Key Learning – to add numbers within 20 using part part whole model.

Engage

16

Tens	Ones

Write it

Tens	Ones

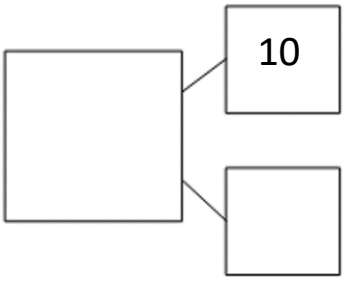

Draw it

Partition it

Complete the part part whole models for the equations. Combine the parts to find the whole.

12 + 4 =

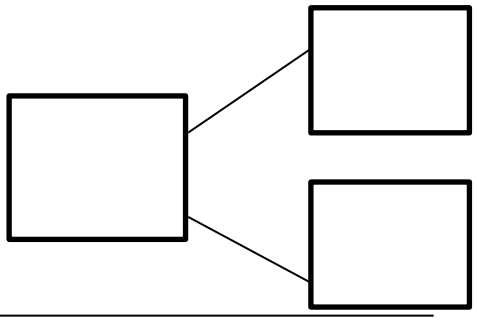

13 + 3 =

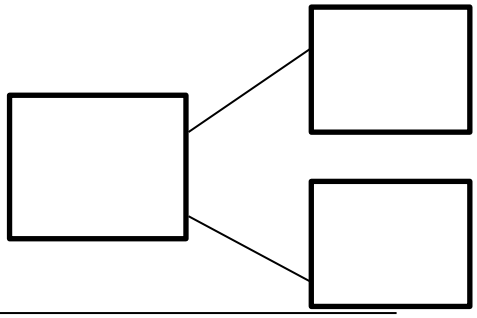

11 + 6 = __

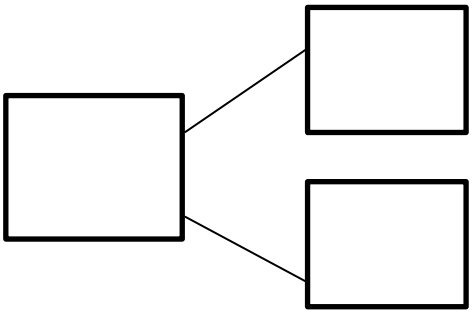

1 + 17 = __

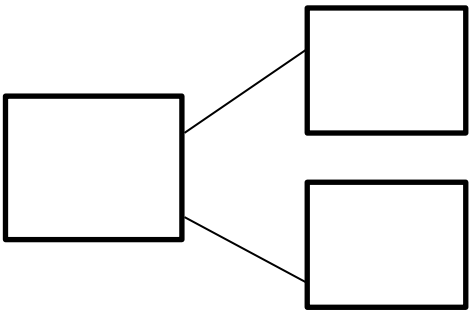

Circle the equation that is incorrect.

True / False

15 + 4 = 19

17 + 3 = 19

11 + 3 = 14

Explain how you know

Fill in the missing number

10 + ___ = 12

18 + ___ = 20

3 + ____ = 15

16 = 12 + ___

Deepening Task:
addition using a part part whole model.

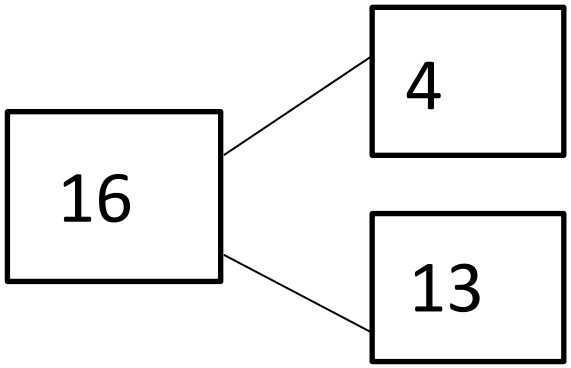

Where have I gone wrong?

13 + 4= 16

Answer

My answer is 17.

I added 6 to the number I started with. What was my number?

_____